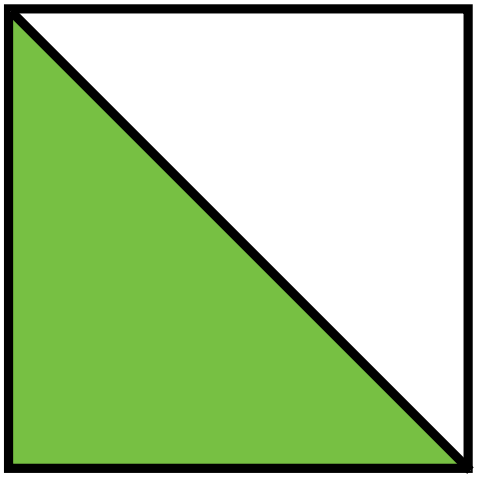

What fraction?

one half

one third

one fourth

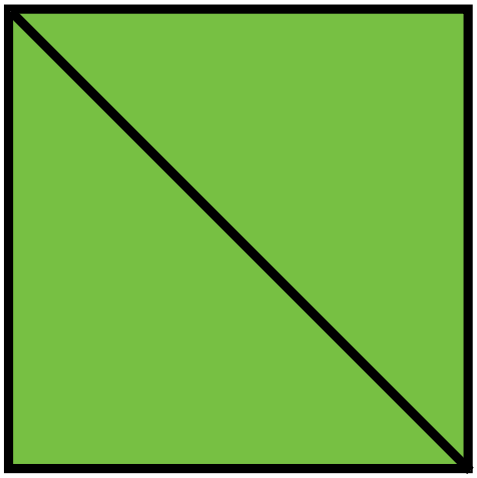

What fraction?

one half

one whole

one third

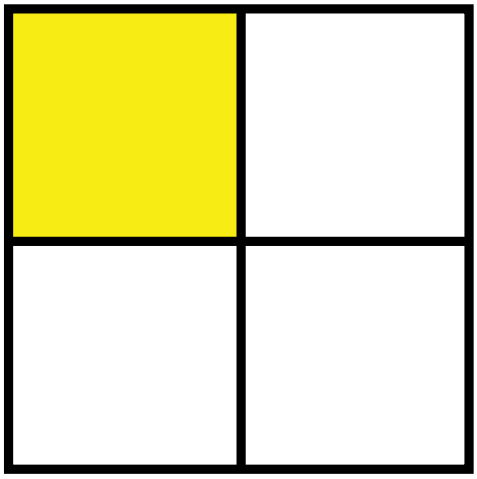

What fraction?

one half

one third

one fourth

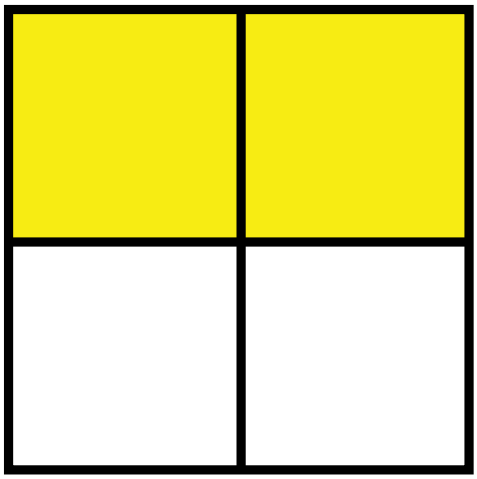

What fraction?

one half

one fourth

one third

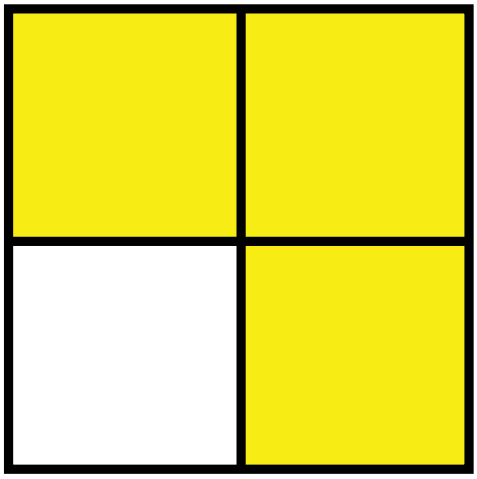

What fraction?

one fourth

two fourths

three fourths

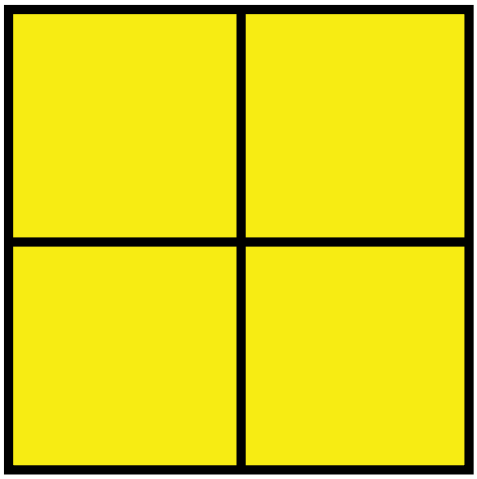

What fraction?

one half

one whole

two fourths