MASTER MATH WITH SARIKA

Subtract to find the answer.

1. 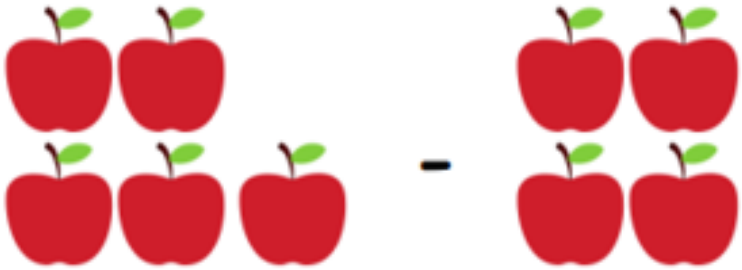 = _____

2. 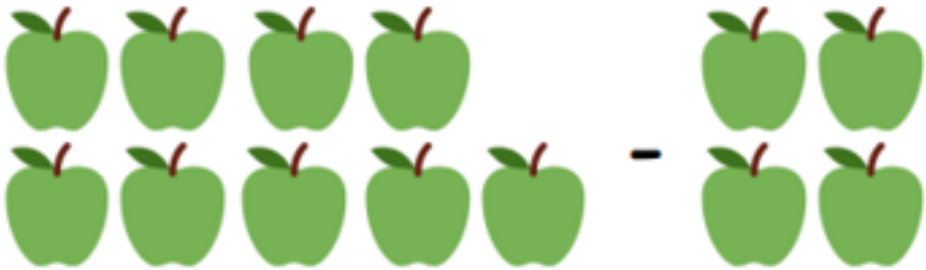 = _____

3. 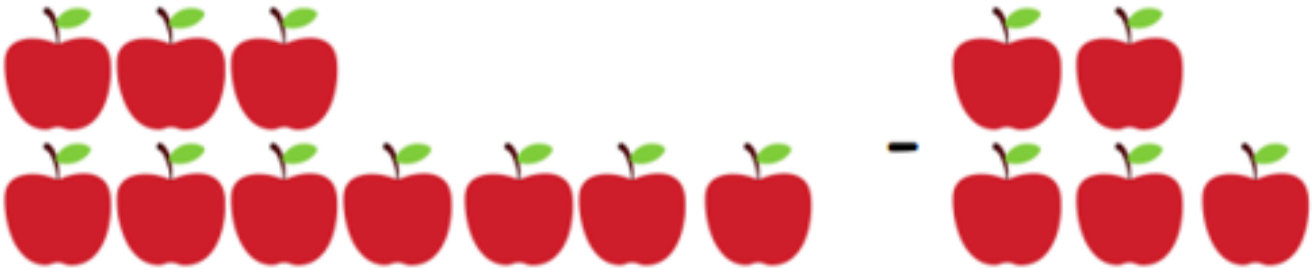 = _

4. 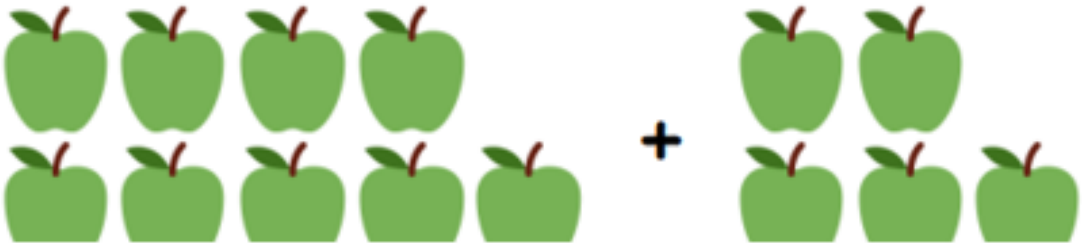 = _____

5. 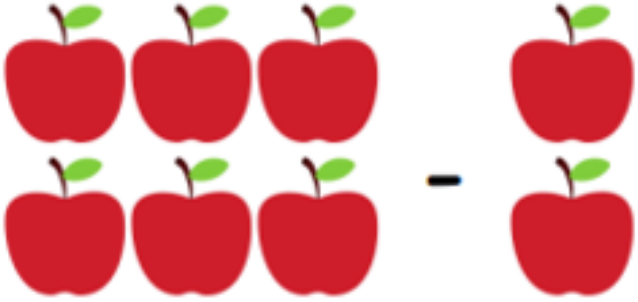 = _____