LET'S COUNT SHAPES!

MASTER MATH WITH SARIKA

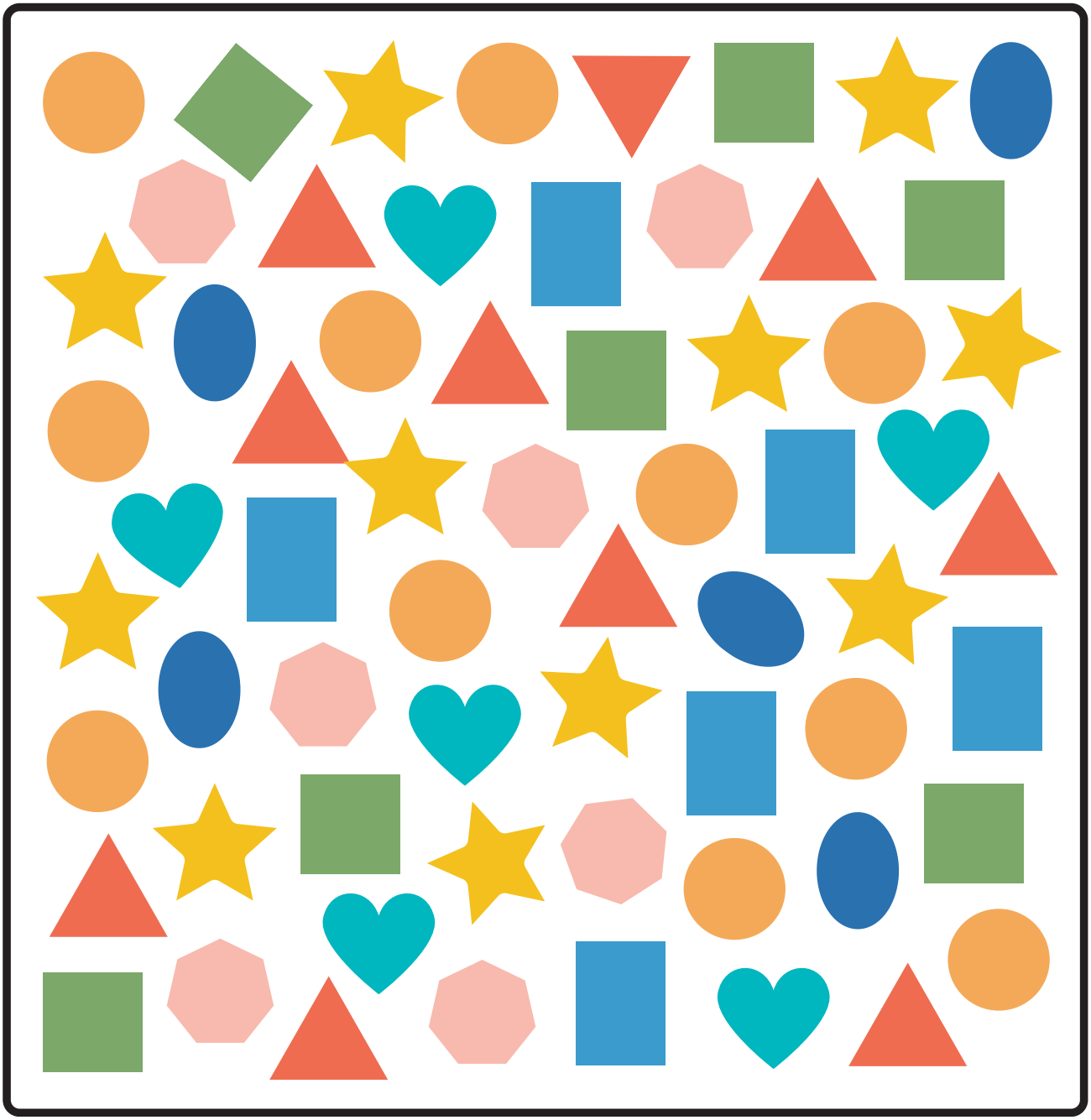

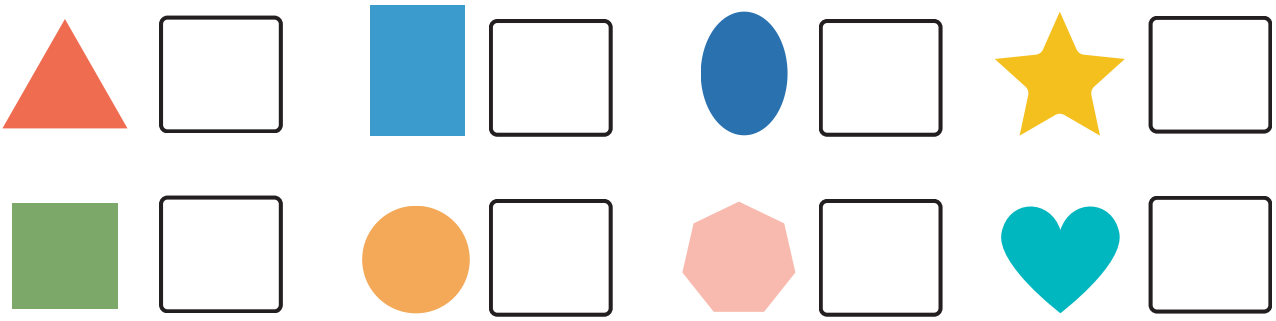

Count and write your answers in the chart below